Name : _____ Date : _____

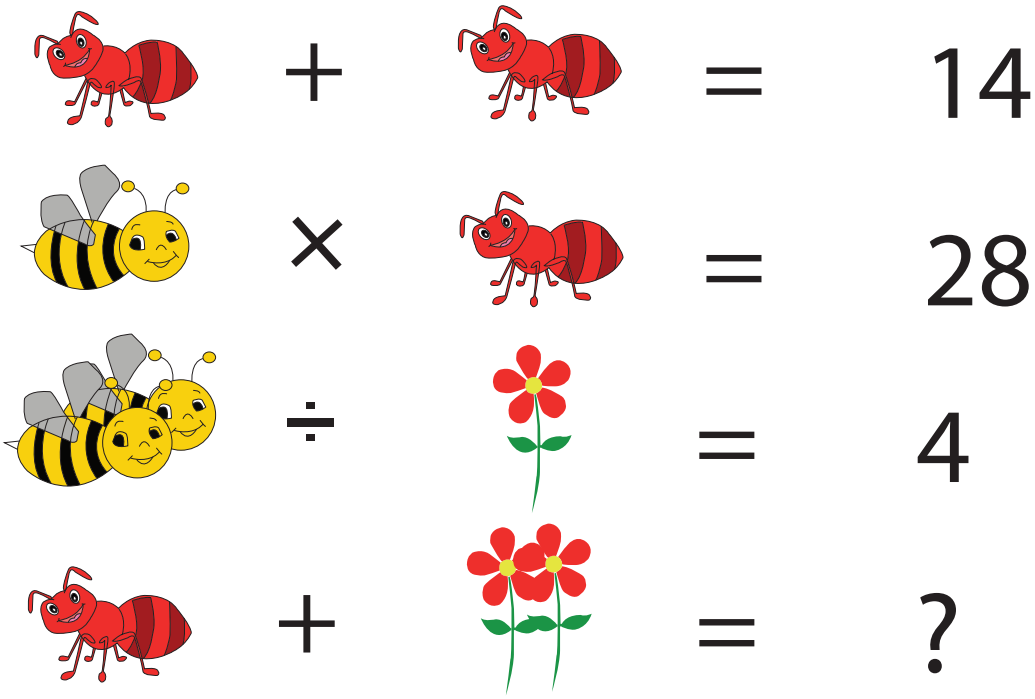

3 15 20 11

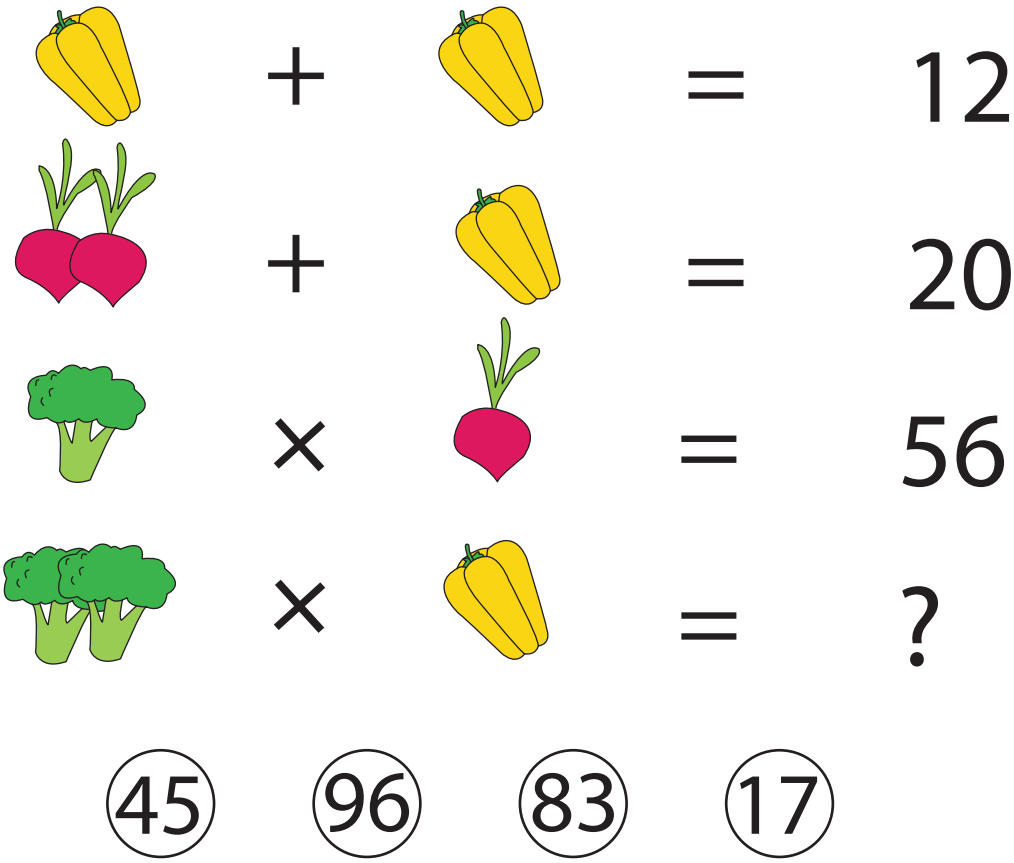

45 96 83 17