Name : _____ (Answer Key) Date : _____

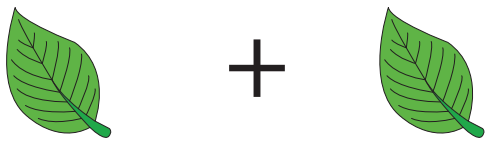 + = 14

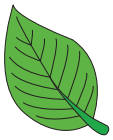 - 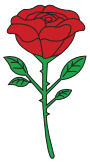 = 4

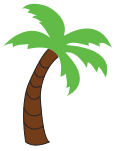 + 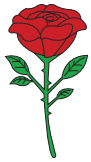 = 11

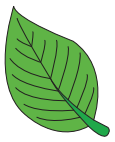 + 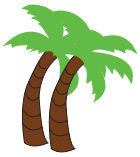 = ?

10 4 23 18

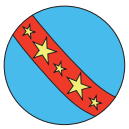 + 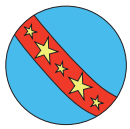 = 8

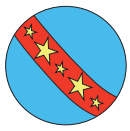 + 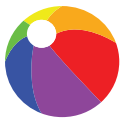 = 10

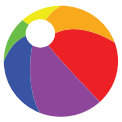 + 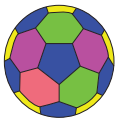 = 17

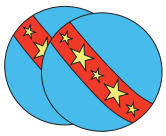 + 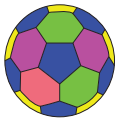 = ?

23 19 15 9