Name : _____ (Answer Key) Date : _____

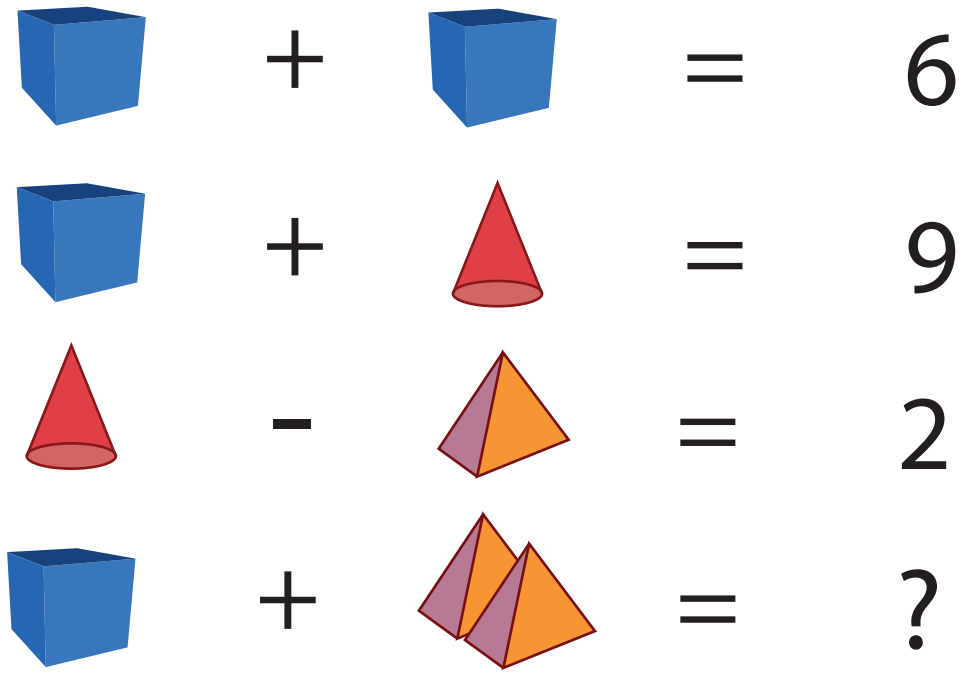

5 11 4 12

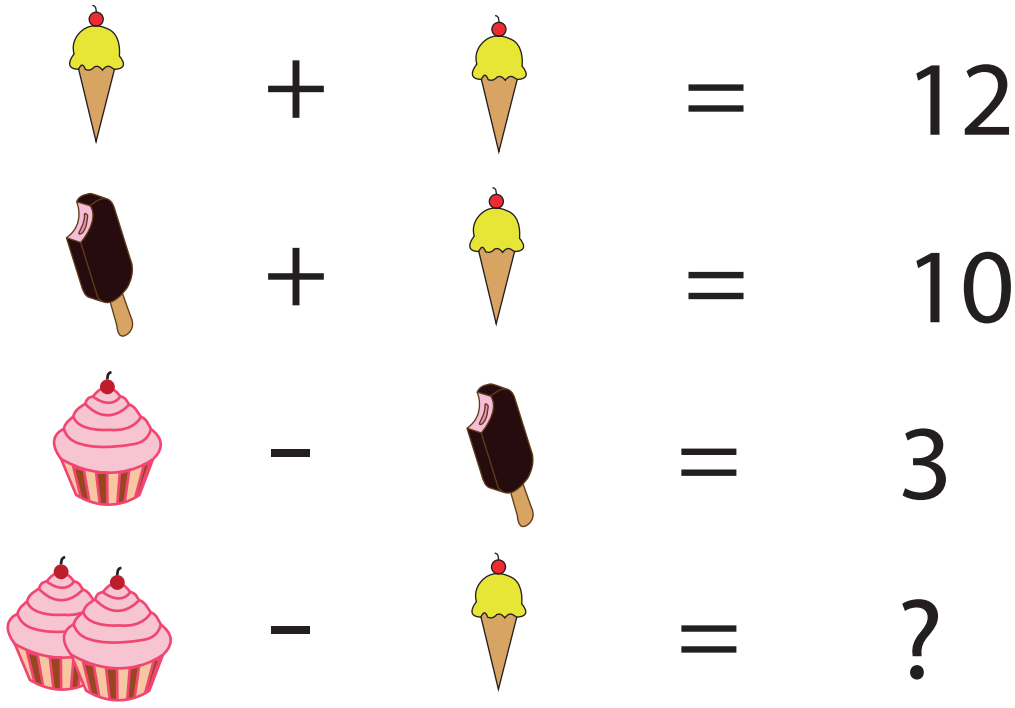

6 14 8 11