Name : _____ Date : _____

Square

Trace these Squares:

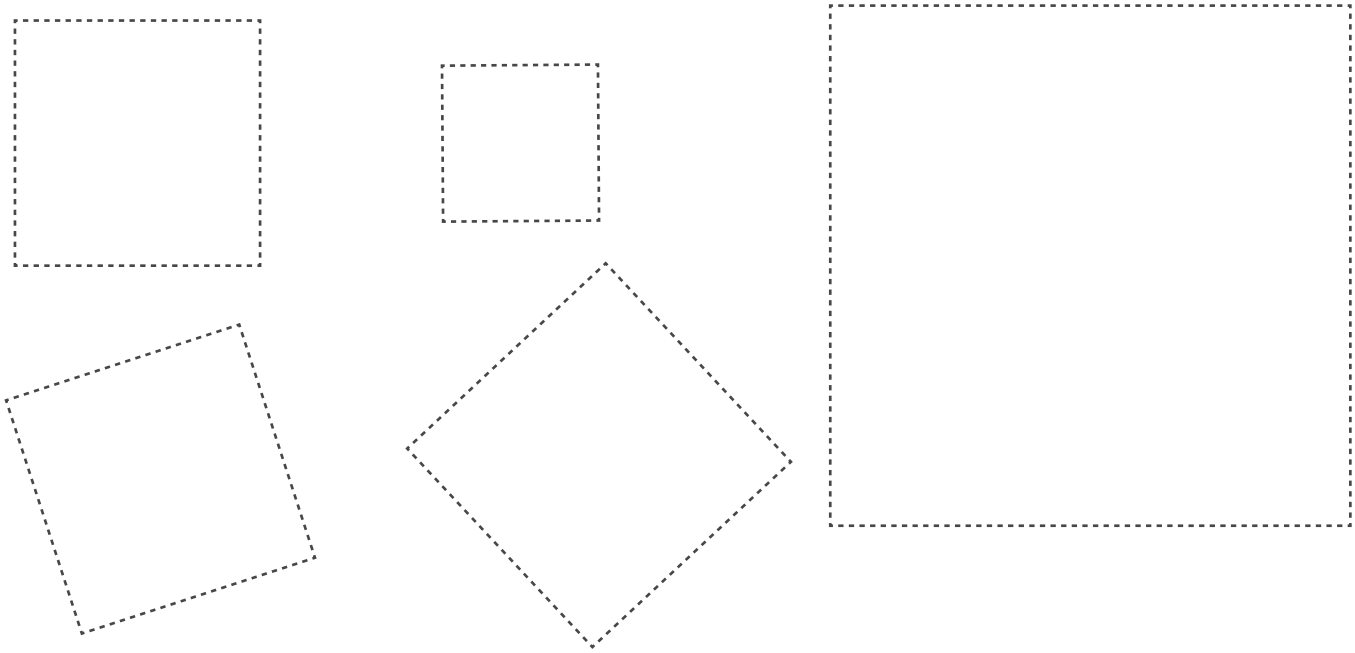

Draw some Squares below:

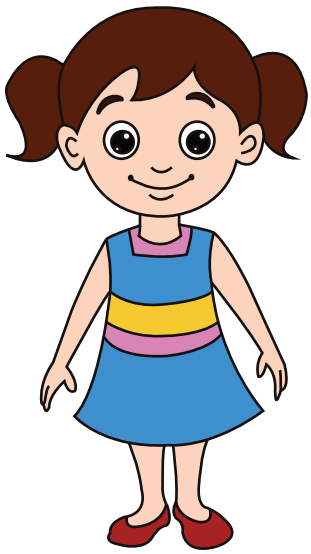

A square is closed, two-dimensional shape with 4 equal sides.